NCFE CACHE

NCFE CACHE Level 3 Applied General Award in Health and Social Care (603/2913/0)

NCFE CACHE Level 3 Applied General Certificate in Health and Social Care (603/2914/2)

Assessment code: **AGAHSC**
Paper number: **Past paper**
Assessment date: **Thursday 9 March 2023**

Time allowed: **1 hour 45 minutes**
Time: **9.00am – 10.45am**

Learner instructions

- Use black or blue ink.
- Answer **all** questions.
- Read the scenario and each question carefully.
- You **must** write your responses in the spaces provided.
- You may do rough work in this answer book. Cross through any work you do not wish to be marked.
- If you use a supplementary answer booklet, you must add your learner name, learner number and centre number to the front cover of the booklet. Insert your supplementary answer booklet inside this question paper at the end of your test.
- All of the work you submit **must** be your own.

Learner information

- The marks available for each question are shown in brackets.
- The maximum mark for this paper is 84.

Do not turn over until the invigilator tells you to do so.

Past paper

Please complete / check your details below

Learner Name:

Centre Name:

Learner Number:

Centre Number:

Read the scenario below and answer the questions that follow.

Answer **all** questions in the spaces provided.

Safia is aged 68 years. Safia and her husband George live in a village with a large population of retired residents.

Two years ago, Safia was diagnosed with cancer. Safia was offered medication to treat her symptoms, but she refused. Safia received support to maintain her independence. She was also given short breaks in a nursing home when needed.

As Safia's illness progressed, she began to have difficulty making decisions. Eventually Safia's husband, George, became unable to care for Safia at home. George decided Safia would receive the best care in a hospice.

Before her illness, Safia enjoyed looking after her grandson, swimming, and organising community events to support low-income families in the village.

1 (a) Briefly explain **one (1)** reason why a retired population could increase the need for health and social care services **and** give **one (1)** example of a health and social care service that may be needed.

[2 marks]

Reason _____

_____

_____

Example of service _____

1 (b) Many of the retired residents receive informal care.

Briefly explain **one (1)** way the availability of informal care can influence the need for health and social care services.

[1 mark]

_____

_____

Past paper

DO NOT WRITE IN THIS AREA

DO NOT WRITE IN THIS AREA

DO NOT WRITE IN THIS AREA

DO NOT WRITE IN THIS AREA

1 (c) Service providers have introduced the 'co-production approach' to improve health and social care services for the residents.

Describe the co-production approach in health and social care.

[2 marks]

_____

_____

_____

_____

2 (a) During her illness, Safia has used 'needs-led provision'.

State **two (2)** features of needs-led provision.

[2 marks]

Feature 1 _____

_____

Feature 2 _____

_____

Please turn over for the next question

Past paper

2 (b) Before her illness, Safia enjoyed swimming and organising community events.

Explain **one (1)** way **each** of Safia's leisure activities may have impacted on her development.

[4 marks]

Swimming _____

_____

_____

_____

Organising community events _____

_____

_____

_____

3 (a) Identify **three (3)** services a nursing home provides.

[3 marks]

1 _____

_____

2 _____

_____

3 _____

_____

Past paper

DO NOT WRITE IN THIS AREA

DO NOT WRITE IN THIS AREA

DO NOT WRITE IN THIS AREA

DO NOT WRITE IN THIS AREA

3 (b) Identify **three (3)** services a hospice provides.

[3 marks]

1 _____

_____

2 _____

_____

3 _____

_____

Please turn over for the next question

Past paper

4 Discuss the benefits to Safia of maintaining her independence during her illness.

[6 marks]

DO NOT WRITE IN THIS AREA

DO NOT WRITE IN THIS AREA

Past paper

DO NOT WRITE IN THIS AREA

DO NOT WRITE IN THIS AREA

5 (a) Confidentiality and dignity are two care values that health and social care practitioners caring for Safia promote.

Define what is meant by **both** 'confidentiality' **and** 'dignity'.

[2 marks]

Confidentiality _____

_____

Dignity _____

_____

5 (b) Identify **and** briefly explain **two (2)** ways health and social care practitioners can promote an individual's dignity.

[4 marks]

1 _____

_____

_____

_____

2 _____

_____

_____

_____

Past paper

6 Safia and George need to make decisions about Safia's care.

Discuss how the Mental Capacity Act 2005 can support Safia and George to make decisions about Safia's care.

[9 marks]

Past paper

DO NOT WRITE IN THIS AREA

DO NOT WRITE IN THIS AREA

DO NOT WRITE IN THIS AREA

DO NOT WRITE IN THIS AREA

7 (a) Safia's care has been influenced by the National Institute for Health and Care Excellence (NICE).

State **two (2)** roles of the National Institute for Health and Care Excellence (NICE).

[2 marks]

1 _____

2 _____

Please turn over for the next question

Past paper

7 (b) George would like to know how health and social care organisations can support Safia.

Describe **one (1)** way 'Healthwatch England' supports service users **and one (1)** way **'**Health and Well-being boards' support service users.

[4 marks]

Healthwatch England _____

_____

_____

_____

Health and Well-being boards _____

_____

_____

_____

8 George experienced a significant life event when Safia moved into the hospice.

Discuss how Safia's move into the hospice may have impacted on George's development.

[12 marks]

_____

_____

_____

_____

_____

_____

_____

Past paper

DO NOT WRITE IN THIS AREA

DO NOT WRITE IN THIS AREA

DO NOT WRITE IN THIS AREA

DO NOT WRITE IN THIS AREA

Past paper

9 (a) When Safia moved into the hospice, George experienced the transition of living apart from Safia.

Briefly explain how **one (1)** intrinsic factor could support George during this transition.

[2 marks]

9 (b) Briefly explain how **one (1)** extrinsic factor could support George during this transition.

[2 marks]

Past paper

DO NOT WRITE IN THIS AREA

DO NOT WRITE IN THIS AREA

DO NOT WRITE IN THIS AREA

DO NOT WRITE IN THIS AREA

10 (a) Doctors apply a particular model of health and well-being when caring for service users.

Identify the model of health and well-being Safia's doctor would use when caring for Safia.

[1 mark]

_____

10 (b) Describe **three (3)** ways Safia's doctor would apply the model identified in **question 10 (a)** to Safia's care.

[3 marks]

1 _____

_____

2 _____

_____

3 _____

_____

Please turn over for the next question

Past paper

10 (c) In Safia's village, a number of low-income families live in poor-quality housing. Some of the adults are unemployed or suffer from ill health.

Using the information above, explain how applying the social model of health and well-being helps practitioners understand reasons for the adult's ill health.

[6 marks]

Past paper

DO NOT WRITE IN THIS AREA

DO NOT WRITE IN THIS AREA

11 Safia's grandson is experiencing significant life events in infancy. Significant life events can affect the emotional development of infants.

Describe **two (2)** significant life events that take place in infancy **and** discuss the short-term effects of **each** life event on an infant's emotional development.

[8 marks]

Life event 1 _____

_____

_____

_____

Short-term effect of life event 1 _____

_____

_____

_____

Life event 2 _____

_____

_____

_____

Short-term effect of life event 2 _____

_____

_____

_____

DO NOT WRITE IN THIS AREA
DO NOT WRITE IN THIS AREA
Past paper

12 (a) Safia's grandson is learning language from his environment.

Describe the meaning of 'conditioning' in relation to children's learning, as used by the theorist Skinner.

[2 marks]

12 (b) Explain Skinner's views on how children learn language.

[4 marks]

Past paper

This is the end of the external assessment

DO NOT WRITE IN THIS AREA

DO NOT WRITE IN THIS AREA

DO NOT WRITE IN THIS AREA
DO NOT WRITE IN THIS AREA

This page is intentionally left blank.

Past paper

This page is intentionally left blank

Past paper

DO NOT WRITE IN THIS AREA

DO NOT WRITE IN THIS AREA

DO NOT WRITE IN THIS AREA

DO NOT WRITE IN THIS AREA

This page is intentionally left blank

Past paper

To be completed by the examiner			
Question	Mark	Question	Mark
1 (a)		7 (a)	
1 (b)		7 (b)	
1 (c)		8	
2 (a)		9 (a)	
2 (b)		9 (b)	
3 (a)		10 (a)	
3 (b)		10 (b)	
4		10 (c)	
5 (a)		11	
5 (b)		12 (a)	
6		12 (b)	
		TOTAL MARK	

Past paper

All the material in this publication is © NCFE.