NCFE Level 3 Applied General Certificate in Music Technology (601/6779/8)

Past Paper

Wednesday 12 June 2019 **9.30 am – 11.30 am**

Time allowed: 2 hours

Learner instructions

- Use black or blue ink.
- Answer **all** questions.
- Read each question carefully.
- Write your responses in the spaces provided.
- All of the work you submit **must** be your own.

Learner information

- The marks available for each question are shown in brackets.
- The maximum mark for this paper is 80.
- You may use a calculator.

Resources

- Headphones
- individual workstation with listening capabilities
- audio files:
  - Audio File Section 1
  - Audio File Section 2
  - Audio File Section 3
  - Audio File Section 4

To be completed by the examiner	Mark
Section 1	
Section 2	
Section 3	
Section 4	
Section 5	
Section 6	
TOTAL MARK	

Please complete the details below clearly and in BLOCK CAPITALS.

Learner name _____

Centre name _____

Learner number [ ] Centre number [ ]

Do not turn over until the Invigilator tells you to do so.

Past Paper

All the material in this publication is copyright © NCFE.

Examiner use only

Section 1

This section has a possible 10 marks.

We recommend that you spend 15 minutes on this section.

Answer **all** questions in the spaces provided.

Questions in Section 1 relate to the audio file labelled '**Audio File Section 1**'.

---

1 **Figure 1** shows a MIDI Note-on message.

Figure 1

1001 0000 0011 1100 0111 1111

Which **one** of the following terms best describes the function of the last 8-bit byte of the MIDI Note-on message shown in **Figure 1**?

[1 mark]

A Pitch Bend

B Sustain

C SysEx

D Velocity

Answer _____

Past Paper

2

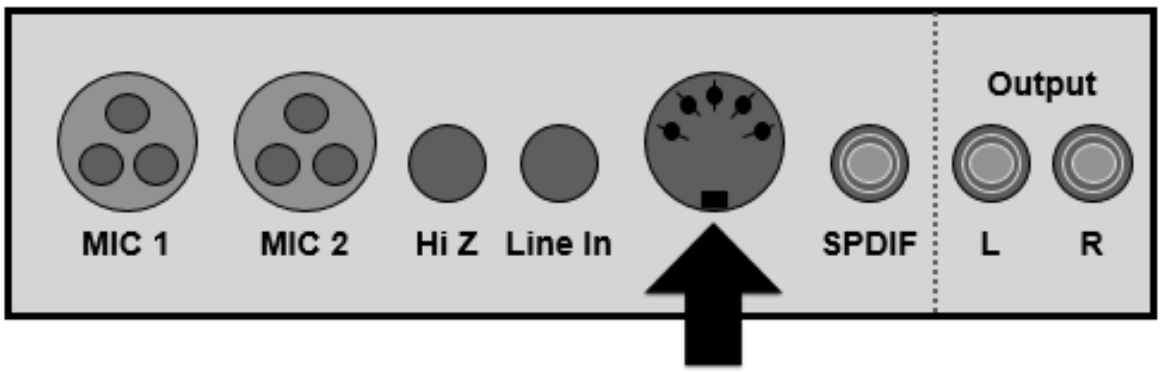

Figure 2

Figure 2 shows an audio/MIDI interface.

Identify **two** peripheral devices that could be connected to the MIDI IN connector shown by the arrow in **Figure 2**.

[2 marks]

Device 1: _____

Device 2: _____

3 Explain **one** advantage of using real-time MIDI input over step-time input when recording a performance.

[2 marks]

_____

_____

_____

_____

4 What effect has been applied to the drums between 00:33 and 00:45 in **Audio File Section 1**?

[1 mark]

_____

Past Paper

Examiner use only

5 Explain how **one** Digital Audio Workstation (DAW) arranging feature has been used to alter the music between 00:33 and 00:45 in **Audio File Section 1**.

[2 marks]

6 A producer is preparing to export **Audio File Section 1** to an MP3 format.

Explain **one** audible disadvantage of exporting audio as an MP3 format file.

[2 marks]

Past Paper

Section 2

This section has a possible 10 marks.

We recommend that you spend 15 minutes on this section.

Answer **all** questions in the spaces provided.

Questions in Section 2 relate to the audio file labelled '**Audio File Section 2**'.

7

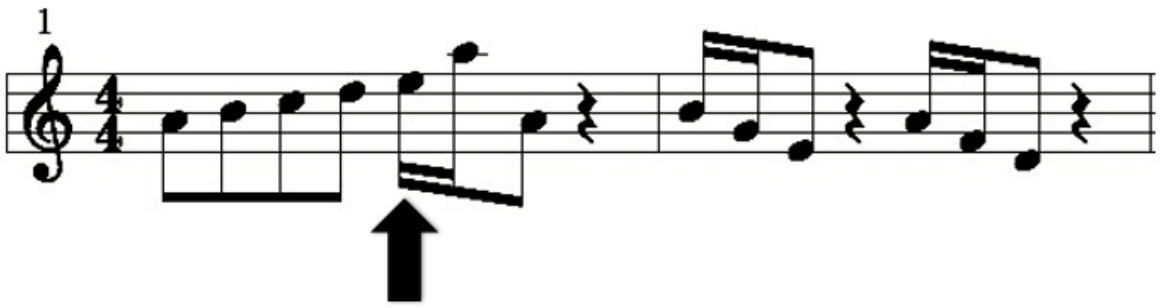

Figure 3

Figure 3 shows the melody played by the organ in the first two bars of Audio File Section 2.

Which **one** of the following terms best describes the length of the note shown by the arrow in **Figure 3**?

[1 mark]

A Crotchet

B Quaver

C Semibreve

D Semi-quaver

Answer _____

Past Paper

Examiner use only

8

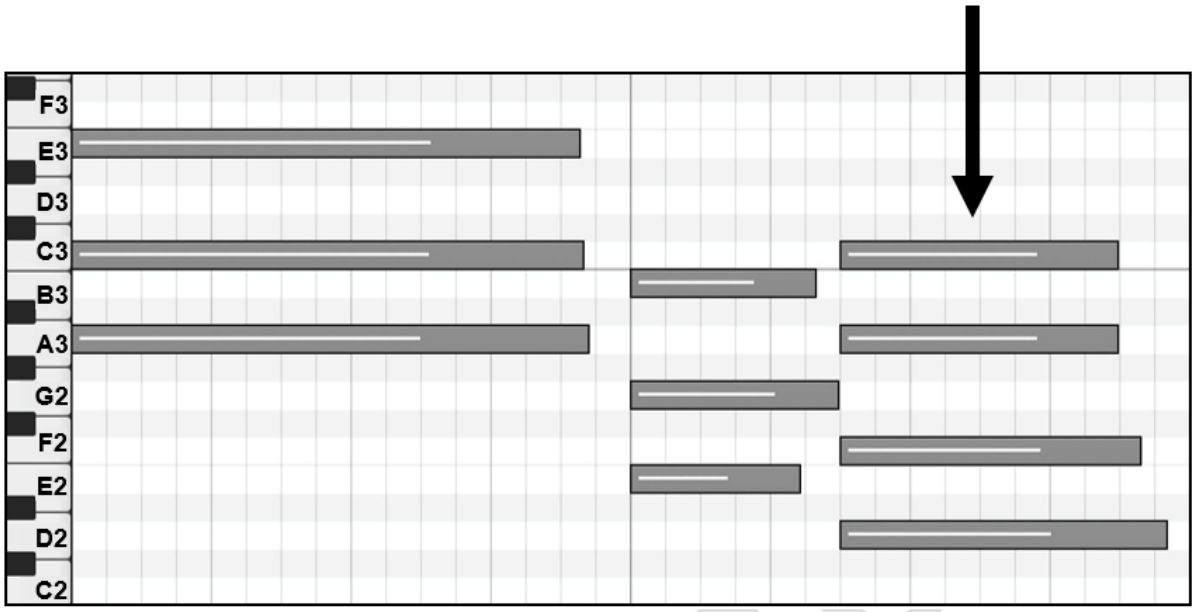

Figure 4

Figure 4 shows a chord that is played at 00:05 in **Audio File Section 2**.

Identify the chord shown by the arrow in **Figure 4**.

[2 marks]

9 Describe how the introduction of new instrumentation affects the texture of the music at 00:59 of **Audio File Section 2**.

[2 marks]

10 Identify the structure of the song in **Audio File Section 2**.

[1 mark]

Past Paper

11 Explain how the rhythm of the electric guitar part changes at 00:29 in **Audio File Section 2**.

[2 marks]

12 The organ melody heard from 00:00 to 00:28 in **Audio File Section 2** is a phrase repeated four times with a variation in the final two repetitions.

Explain how the changing melody of the organ affects its melodic relationship with the background electric piano chords.

[2 marks]

Past Paper

Please turn over for the next question.

Examiner use only

Section 3

This section has a possible 20 marks.

We recommend that you spend 30 minutes on this section.

Answer **all** questions in the spaces provided.

Questions in Section 3 relate to the audio file labelled '**Audio File Section 3**'.

---

13 The microphone being used on the snare drum in **Audio File Section 3** is capturing a lot of unwanted spill from the other parts of the drum kit.

Identify an appropriate microphone polar pattern that would reject unwanted sound sources.

[1 mark]

---

14 Which **one** of the following statements best describes the term over-dubbing?

[1 mark]

A Recording a short part for the purpose of looping

B Recording additional versions of the same musical part

C Recording an initial part

D Recording over an unsatisfactory take

Answer _____

Past Paper

15

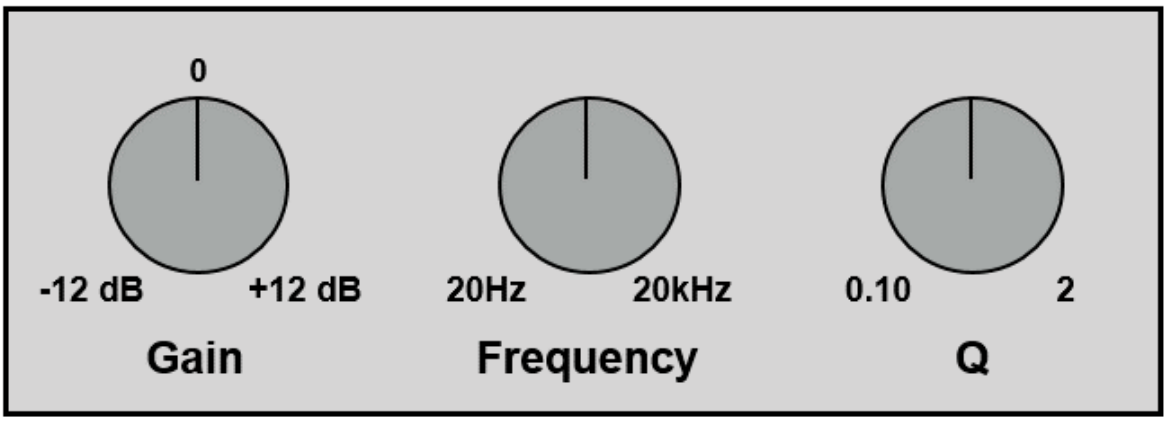

Figure 5

Figure 5 shows the settings for a single-band EQ.

The vocal in **Audio File Section 3** has a noticeable balance issue. There is a lot of sibilance (emphasis of 't' and 's' sounds) when certain words are sung.

Explain how the Frequency **and** Q controls in **Figure 5** would be used to reduce the sibilance.

[4 marks]

Frequency

Q Control

Past Paper

Examiner use only

16

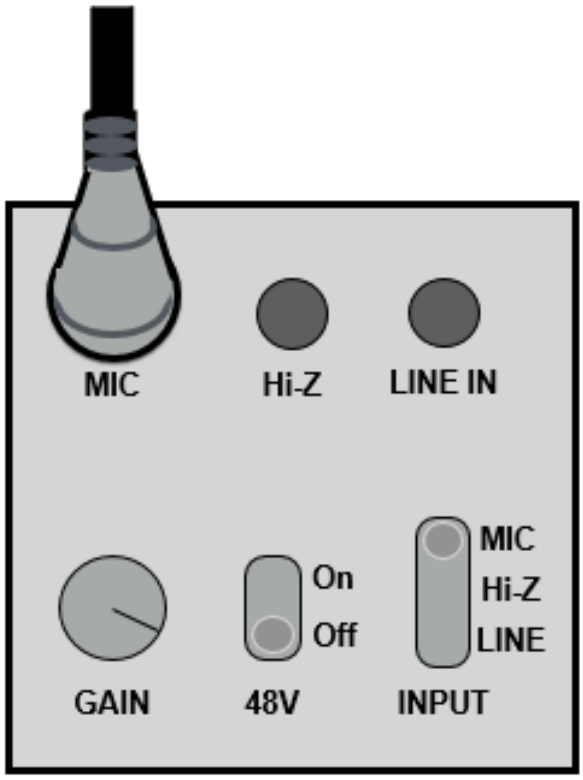

Figure 6

Figure 6 shows an audio interface.

A band called The Flaming Fretboards have plugged a condenser microphone into the MIC input of their audio interface to record vocals. The microphone is not producing any output.

Explain how you would resolve the output problem by changing **one** of the settings shown in **Figure 6**.

[2 marks]

Past Paper

17 The Flaming Fretboards have multi-track recordings made on analogue tape. They have decided to create digital backup copies of these recordings.

Explain **one** advantage of transferring analogue tape recordings to digital hard disk recorders for long-term storage.

[2 marks]

Please turn over for the next question.

Past Paper

Examiner use only

18 The producer of The Flaming Fretboards often uses a laptop DAW system.

Evaluate the impact of portable DAWs on the recording industry in the 21st century.
[10 marks]

Past Paper

Section 4

This section has a possible 20 marks.

We recommend that you spend 30 minutes on this section.

Answer **all** questions in the spaces provided.

Questions in Section 4 relate to the audio file labelled '**Audio File Section 4**'.

19 Sound can be produced using various different types of synthesis.

Identify **three** characteristic features of FM synthesis.

[3 marks]

1. _____

_____

2. _____

_____

3. _____

_____

20 The bit-depth of the drums has been reduced from 00:27 onwards in **Audio File Section 4**.

Describe how the reduced bit-depth affects the drum part.

[2 marks]

_____

_____

_____

_____

Past Paper

Examiner use only

21 Identify the type of filter that has been applied across the whole mix between 00:24 and 00:26 of **Audio File Section 4**?

[1 mark]

A Band-pass filter

B High-pass filter

C Low-pass filter

D High-cut filter

Answer _____

22 Explain how **two** envelope settings have been audibly manipulated on the synth part at 00:40 of **Audio File Section 4**.

[4 marks]

1. _____

_____

_____

_____

2. _____

_____

_____

_____

Past Paper

23 **Audio File Section 4** features a sampled acoustic drum kit.

Evaluate the processes and equipment required to prepare and sample an acoustic drum kit.

[10 marks]

Past Paper

Examiner use only

Section 5

This section has a possible 10 marks.

We recommend that you spend 15 minutes on this section.

Answer **all** questions in the spaces provided.

24 You have been asked to create a technical plan for The Flaming Fretboards' next tour. You can choose passive or active stage monitors.

State **one** advantage of using passive stage monitors.

[1 mark]

_____

_____

25 Which **one** of the following activities would you **not** expect to take place at a technical rehearsal?

[1 mark]

A Learning the musical parts

B Placement of backline equipment

C Setting sound levels for Front of House

D Setting up monitor mixes for musicians

Answer _____

26 The Flaming Fretboards are considering touring with a drum machine instead of a drummer.

Identify **one** advantage and **one** disadvantage of a rock band using a drum machine for live performances.

[2 marks]

Advantage

_____

_____

Disadvantage

_____

_____

Past Paper

27 The guitarist in the Flaming Fretboards likes to move around the stage during performances and is often situated far from her backline amplification. The amplifiers are already set to full, but the guitarist can't hear her backline when she is on the other side of the stage.

Describe **one** way to make sure the guitarist can hear herself evenly across all of the stage area.

[2 marks]

28 A DJ will be performing between The Flaming Fretboards' two sets every night on the tour.

Explain **one** advantage and **one** disadvantage of a DJ using **only** CD decks during an event.

[4 marks]

Advantage

Disadvantage

Past Paper

Examiner use only

Section 6

This section has a possible 10 marks.

We recommend that you spend 15 minutes on this section.

Answer **all** questions in the spaces provided.

29 **Figure 6** shows royalty data for different streaming services.

Figure 6

Streaming Service	Royalty Rate	Number of Streams
Centillion Play Music	£0.05	200
Jungle Music	£0.005	4,300
Magnify Music	£0.015	975
Pear Music	£0.06	190
Topaz Streaming	£0.16	325

The Flaming Fretboards have distributed their music across multiple streaming services.

Which **two** services have generated the most income for the band?

[2 marks]

A Centillion Play Music

B Jungle Music

C Magnify Music

D Pear Music

E Topaz Streaming

Answer 1 _____

Answer 2 _____

Past Paper

30 Many bands now choose to distribute their music online instead of using traditional physical formats.

Explain **one** disadvantage of distributing physical products (for example, CD or vinyl) rather than using online digital distribution.

[2 marks]

31 The Flaming Fretboards have decided to release a music video on YouTube before their album is distributed. The video release date is two months before the album release.

Explain **one** possible disadvantage of releasing the video at that time.

[2 marks]

32 The Flaming Fretboards think they might release audio previews of their album. These previews will feature small excerpts from each song.

Explain how the audio previews could help promote the album release.

[2 marks]

Past Paper

Examiner use only

33 The Flaming Fretboards want to promote the release of their album. They only have a limited amount of money to spend on merchandise. They have decided to spend money on either posters or t-shirts. They have asked your advice on which to choose.

Explain which you would choose and justify your choice.

[2 marks]

This is the end of the external assessment

Past Paper